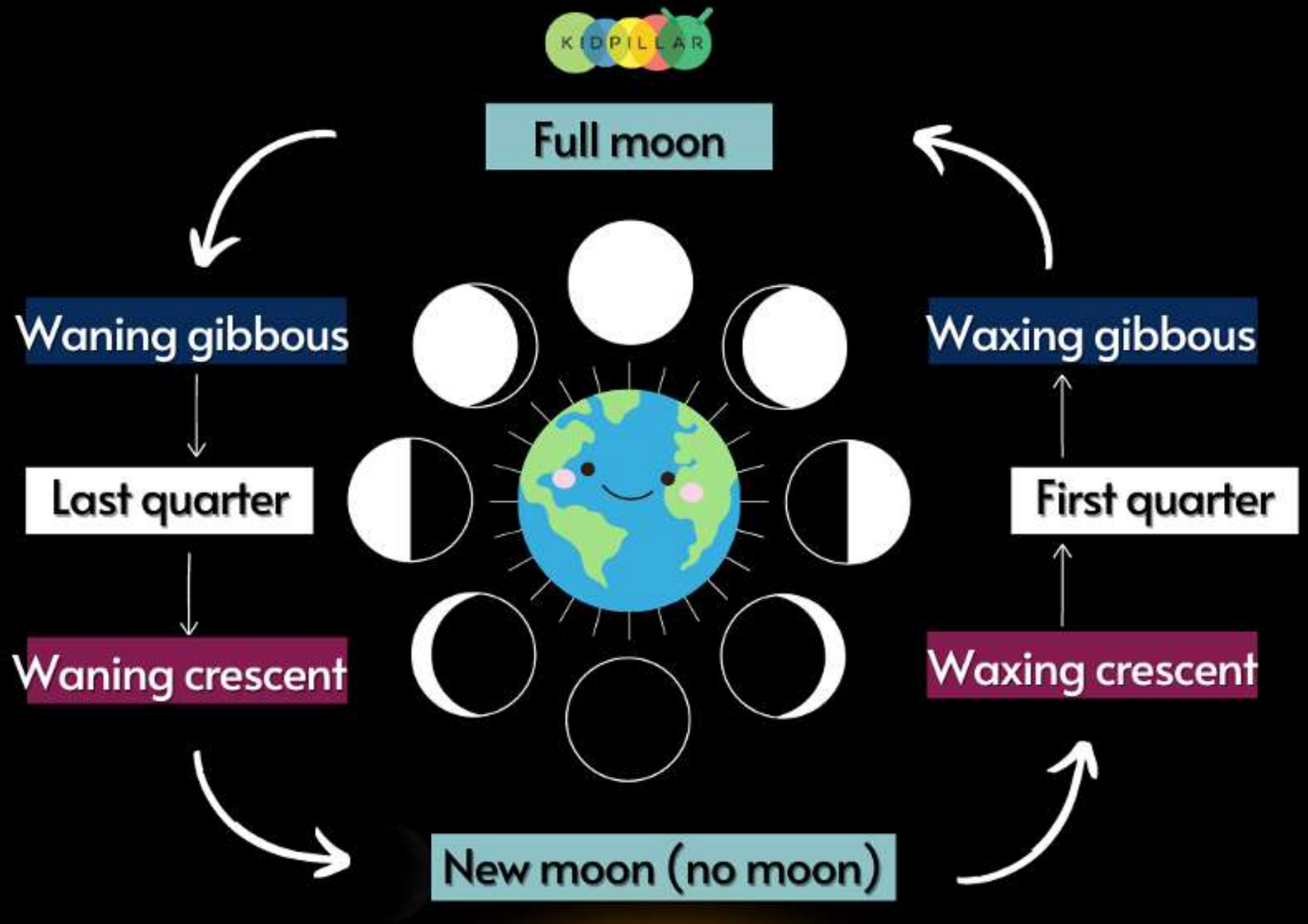

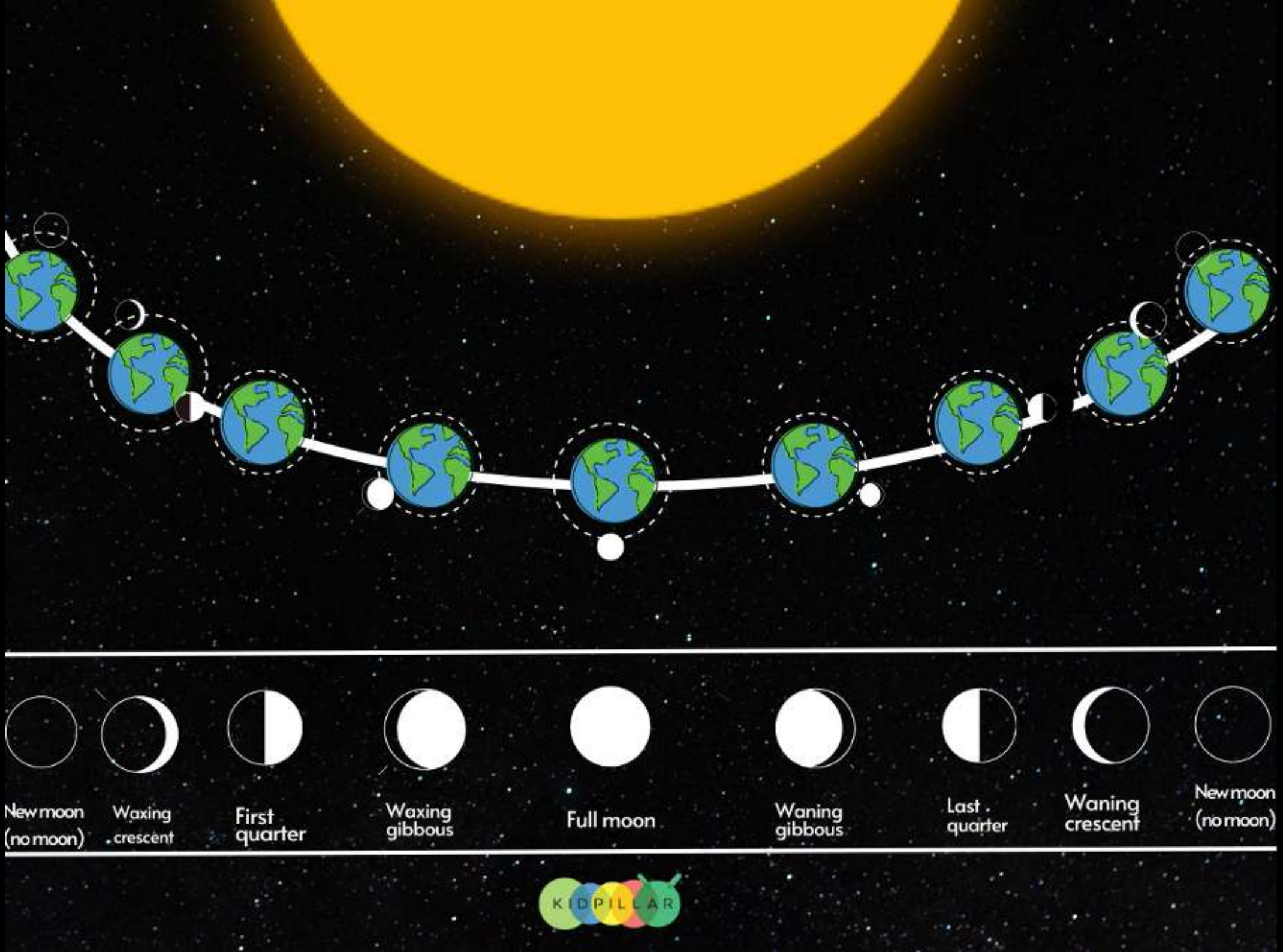

KIDPILLAR
Full moon
Waning gibbous
Last quarter
Waning crescent
New moon (no moon)
Waxing crescent
First quarter
Waxing gibbous

New moon (no moon)
Waxing crescent
First quarter
Waxing gibbous
Full moon
Waning gibbous
Last quarter
Waning crescent
New moon (no moon)
KIDPILLAR

PHASES OF THE MOON

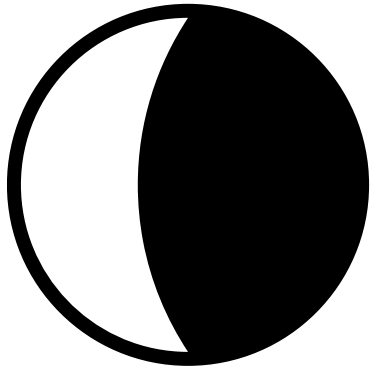

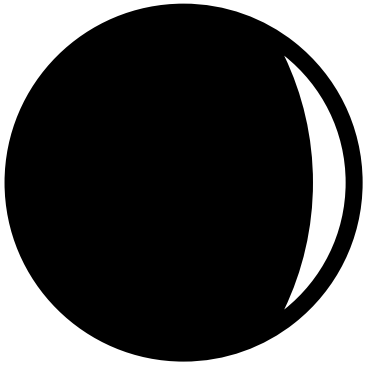

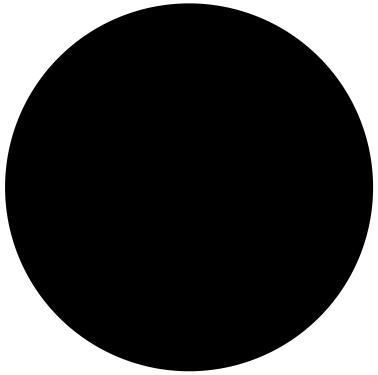

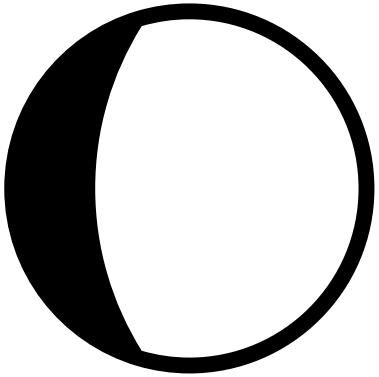

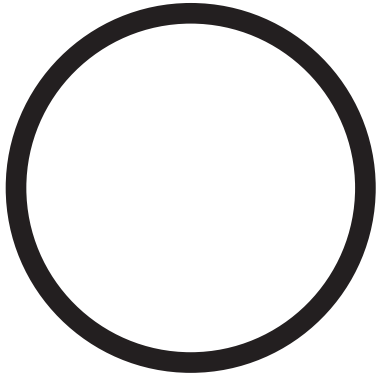

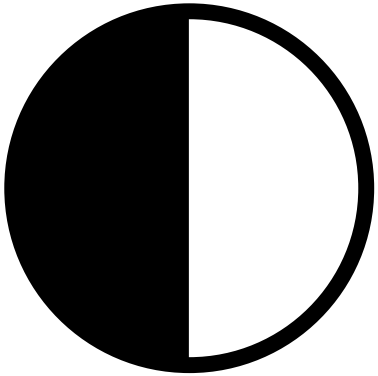

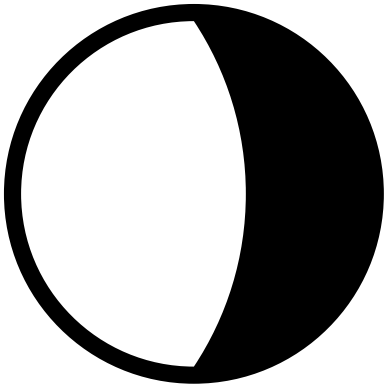

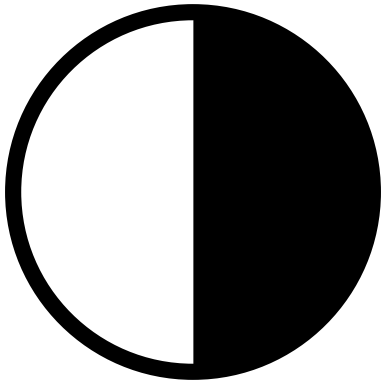

Identify & Write the phase of the Moon

KIDPILLAR

PHASES OF THE MOON

Draw the phase of the Moon according to the instruction.

waxing crescent

first quarter

waxing gibbous

full moon

waning crescent

third quarter

waning gibbous

new moon

KIDPILLAR

PHASES OF THE MOON

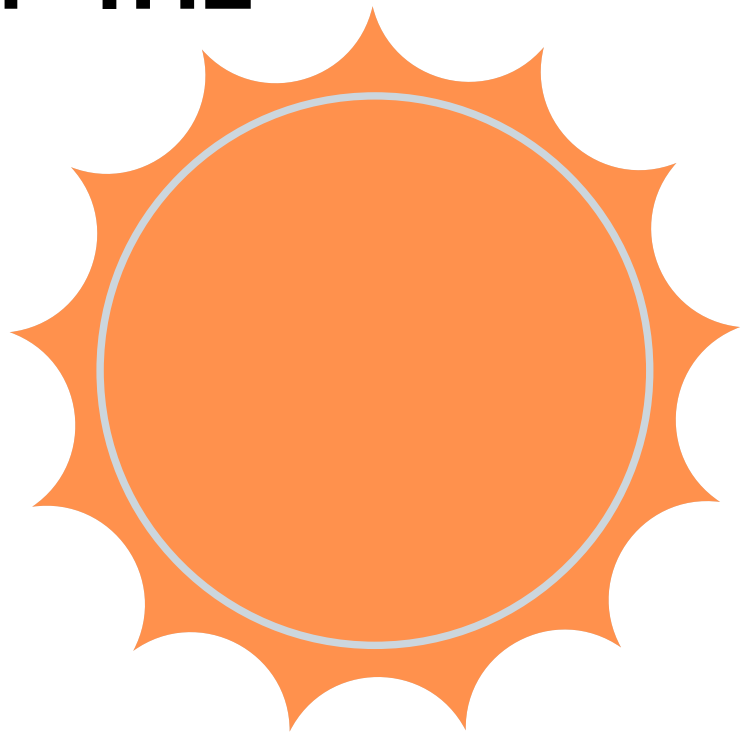

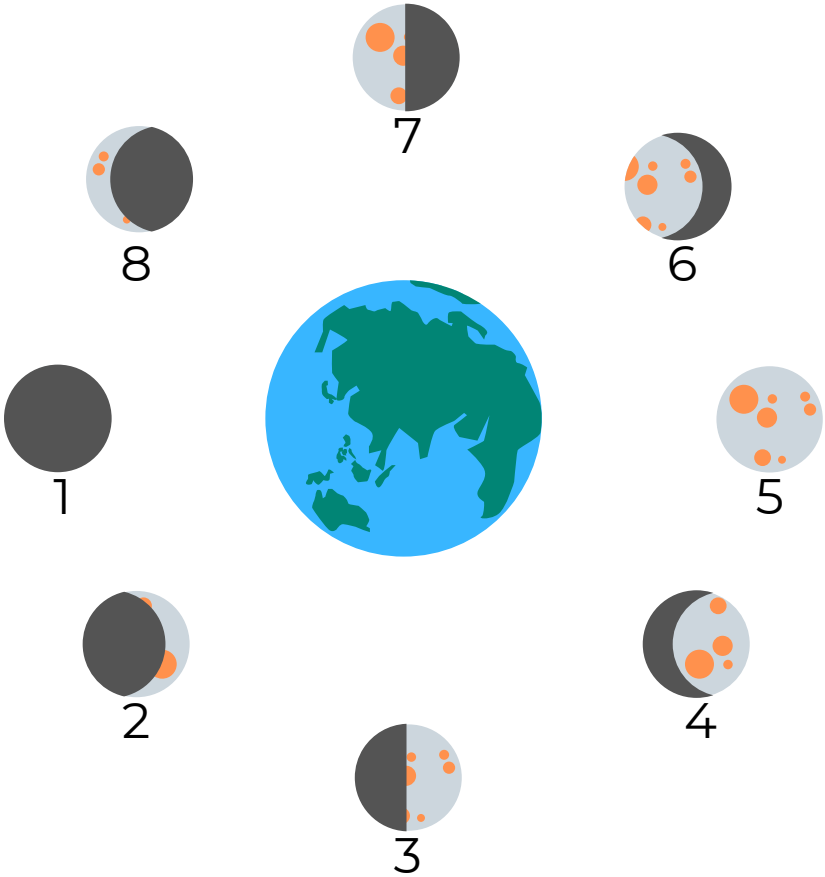

Identify & Write the Phase of Moon

1 _____

2 _____

3 _____

4 _____

5 _____

6 _____

7 _____

8 _____

KIDPILLAR